Layers of the Earth

Name _____

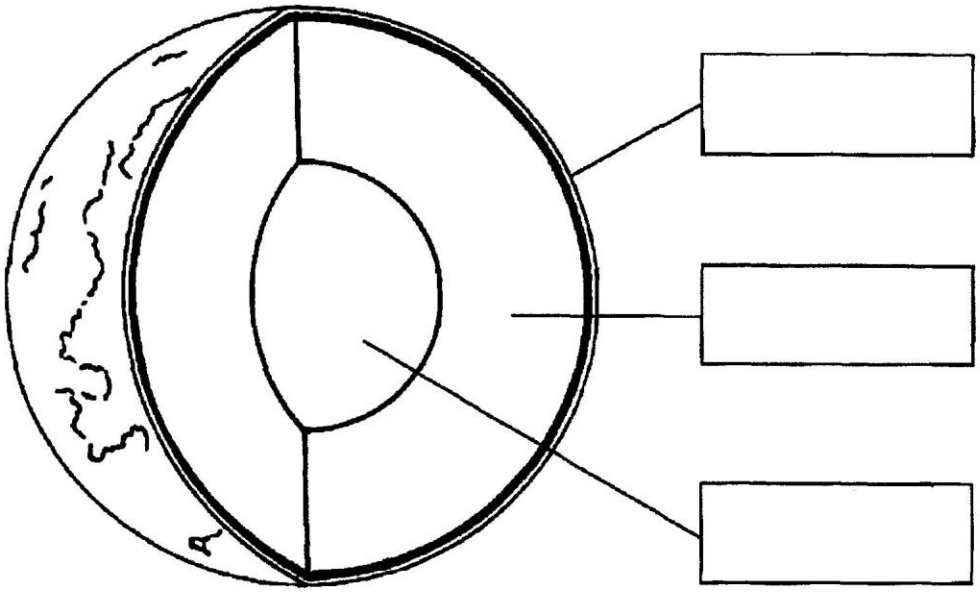

1. Color the layers of the Earth.
2. Cut out the words and paste them in the correct boxes.

Crust	Mantle	Core

Earth Layers Worksheet

Name _____

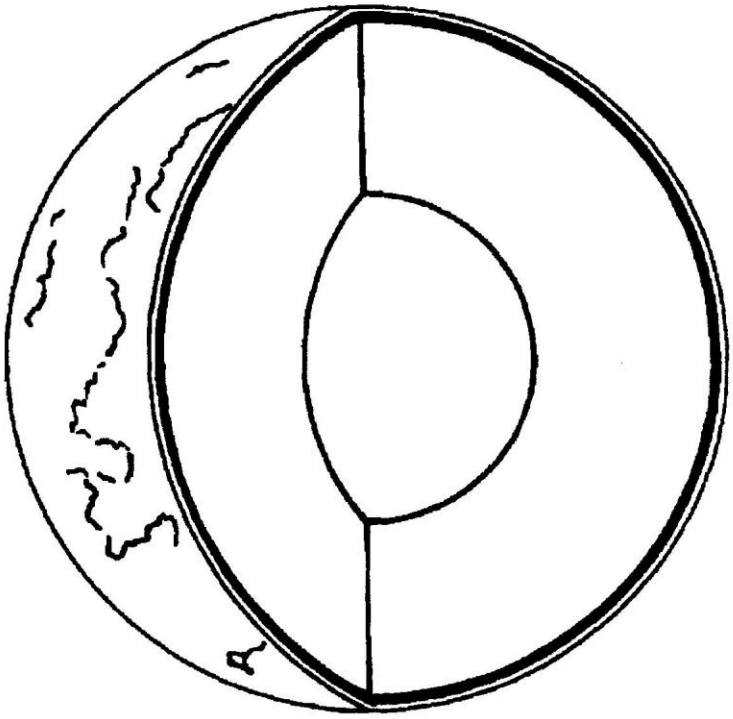

1. Color the core red.
2. Color the mantle yellow.
3. Color the crust blue.
4. Put a brown line around the very hot layer.

A Pizza the Earth

Name _____

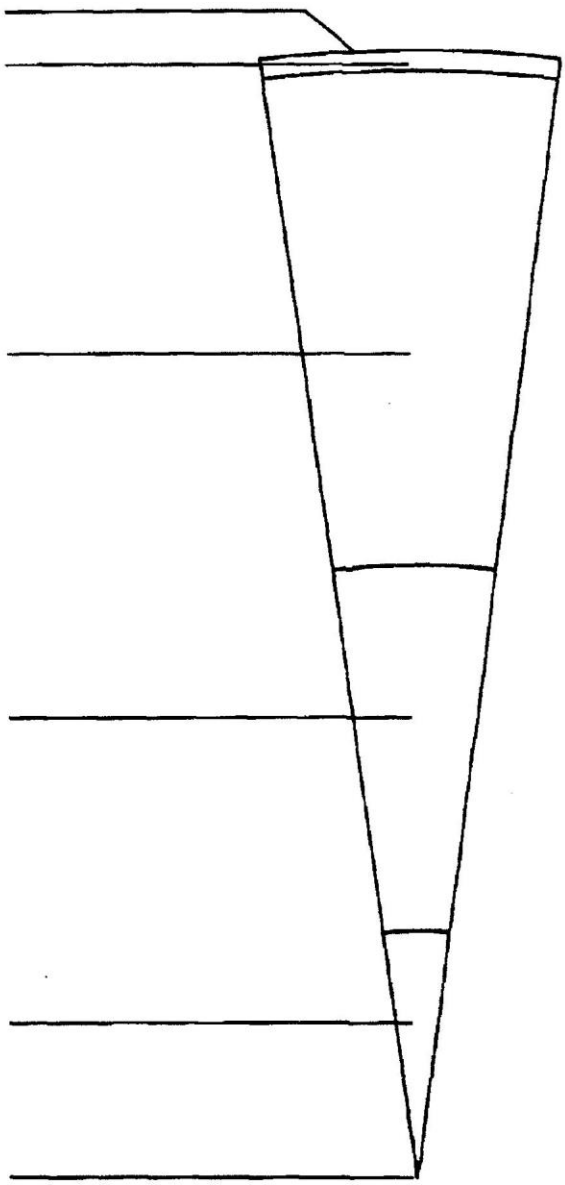

1. Label each layer.
2. Color each layer a different color.

Word Bank

Outer Core
Crust
Mantle
Lithosphere
Inner Core
Center of the Earth

Graph of the Earth Layers

Name _____

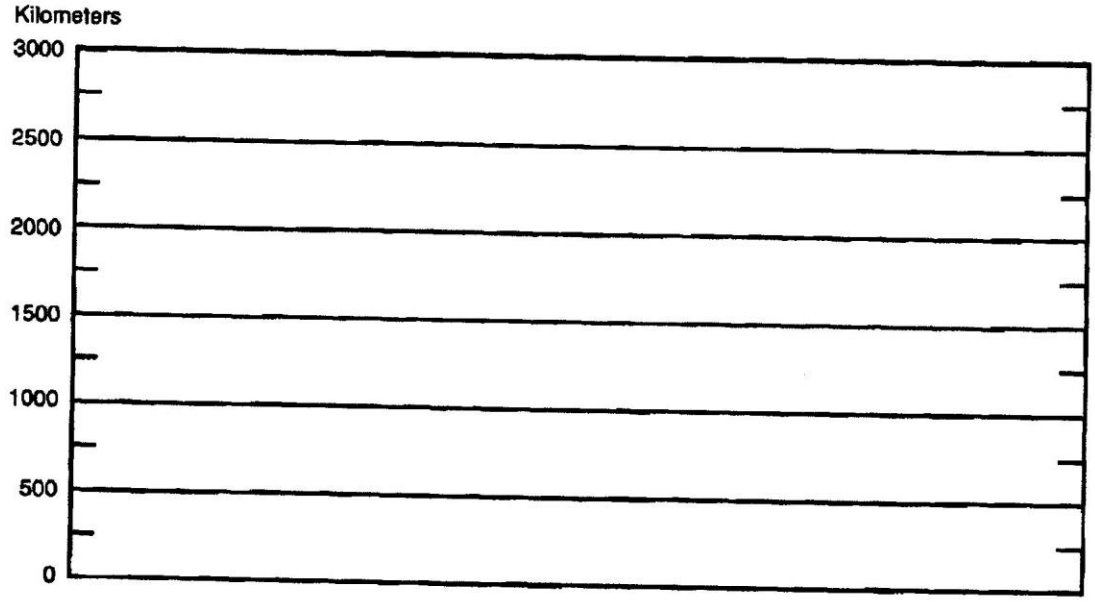

1. Use the following data to construct a bar graph of the thickness of the Earth's layers:

Layer	Thickness in Km
crust	40
lithosphere	100
mantle	2,900
outer core	2,000
inner core	1,400

2. Which layer of the Earth is the thickest?

_____

3. Which layer of the Earth is the thinnest?

_____

4. What is the total thickness of all the Earth's layers?

_____